DIVISIONAL PUBLIC SCHOOL & COLLEGE SAHIWAL
(SUB CAMPUS CHICHAWATNI)

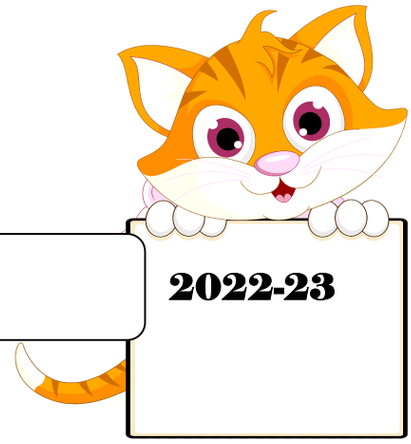

Summer Pack Session

2022-23

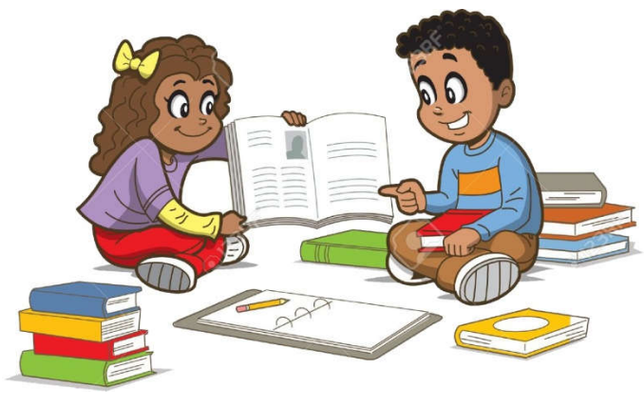

Class- V

Name: _____ **I.D** _____

Class: _____ **Section:** _____

Dear Students,

- **Do you summer vacation Home Work by yourself.**
- **Parents should just guide their children in completing their homework.**
- **Task Partially or completely done by parents or others will not be granted any marks.**
- **Originality of creative work will be appreciated.**
- **Marks will be deducted for untidy work.**
- **The work should be neat & clean.**
- **Do each subject work on a separate note book.**
- **Summer vacation home work of each subject will carry 5 marks separately. These marks will be added to the result of 1st Semester Examination.**
- **Last date of Submission: _____.**
- ✓ **Take a bath daily.**
- ✓ **Brush your teeth twice a day.**
- ✓ **Clip your nails every Friday.**

Relax, Enjoy have loads of fun and come back refreshed.

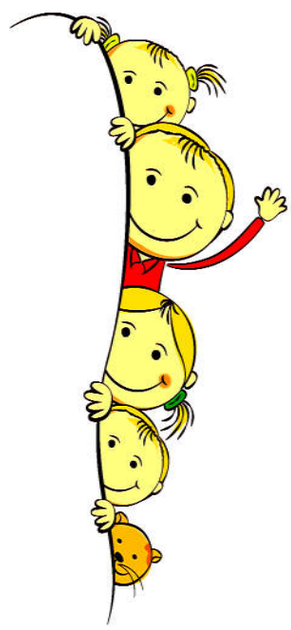

SUMMER VACATION HOME WROK 2022-23

ENGLISH **CLASS: V**

am is are - was were

Put the appropriate word in each gap.

TODAY

1) I _____ a student.
2) She_____at home.
3) You_____bored.
4) My friends_____tired.
5) My sister_____happy.
6) It _____cold today.
7) I _____at home now.
8) They _____Korean.
9) She _____my mother.
10) My name _____Nikita.
11) We _____from Ukraine.
12) That _____right.
13) I_____OK, thanks.
14) They_____ married.
15) I____an English teacher.
16) He ____my father.
17) Tom _____ a carpenter.

YESTERDAY

1) I_____in Canberra last spring.
2) We_____at school last Saturday.
3) Tina___at home yesterday.
4) He _____happy.
5) We_____tired.
6) You _____very busy on Friday.
7) I _____bored yesterday.
8) I_____in the museum.
9) She _____in Brazil last month.
10) They_____late for school.
11) We_____ in the castle
12) They_____on the trip.
13) She_____very hungry.
14) My mother _____ill.
15) The coffee_____ too hot.
16) The cat _____scared.
17) It_____very rainy.

A, AN, THE WORKSHEET

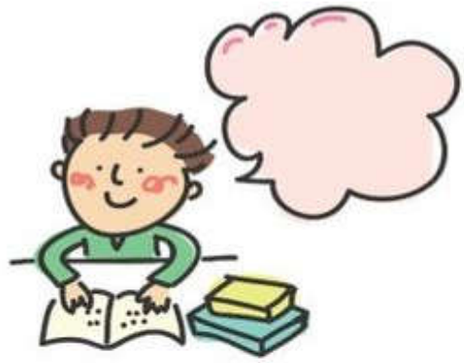

1	_____ horse runs fast.	2	I saw _____ boy running in ____ street.
3	He can pay upon _____ flute very well.	4	I saw _____ old man in _____ street.
5	All _____ boys were present.	6	He is ____ M. Phil.
7	_____ moon is shining in ____ sky.	8	Man is _____ rational being.
9	I have read _____ Arabian Nights.	10	Dawn is _____ English paper.
11	_____ whole milk was spilled.	12	He is _____ European boy.
13	____higher you go, ___cooler it is.	14	We saw ____ snake in ____ grass.
15	____ handle of this jug is durable.	16	He came here ____ hour ago.
17	_____ topic we are discussing, is very interesting.	18	She gave me _____ book.
19	He read _____ book I gave him.	20	_____ less you work, _____ less you gain.
21	I have _____ bag of rice.	22	_____ river is full of water.
23	We rode _____ elephant.	24	He hit himself with _____ stick.

Q.1 Write an answer.

a. List some creatures which live under the sea.

b. What sea creature would you like to meet? Why?

c. What type of cake would you like for your birthday party?

d. If you had a farm, what animals would you like to keep?

e. Describe your home. What do you like best about it?

f. What kind of animal would you like to have as a pet?

g. Name some animals that have whiskers.

h. Do you like to ride a horse? How do you think it would make you feel?

i. Suppose you want to dress as a tiger. What would you use for your costume?

Q.2 Find out meanings of these words.

lonely, neighbor, seaweed, hive, reserve, teach, midday, warm, short, build, season, problem, collect, strength, plain, dangerous, boring, noisy, quiet, awful, chewed, altogether, collect, bought, chase, Important, treat, gentle, injured, mammals, polite, petition, collapse, scampered, mesmerized,

ancient, pleading, gestures, paralyze, anxious, disgust-

ing, exist, core, extinct, evolution, texture, squeeze,

clustered, clumsy, infect, squeeze, mysterious, ditch,

equipment, drifting, emerge, Greedy, melts, mixture, litter, chase,

Q.3 How many words can you write starting with:

a. ch	b. sh	c. si	d. wh
e. br	f. sn	g. fr	h. st

Q.4 Write down feminine of these words:

dad, father, brother, grandfather, lord, nephew, prince, uncle, policeman, actor, prince, mister, negro, poet, sir, son, uncle, drone, wizard, rooster,

Q.5 Write the Opposites of:

before, begin, best, bitter, bottom, open, push, close,

careful, big, early, empty, false, sad, few, high, fat, ugly, soft, difficult, slow, good, cold, fast, rich, strong, sad, young, long, dry, wise, above, all, calm, Important, treat, gentle, injured, tness, mammals,

polite, petition, collapse, scampered, mesmerized,

ancient, pleading, gestures, paralyze, anxious, disgust-

ing, exist, core, extinct, evolution, texture, squeeze,

clustered, clumsy, infect, squeeze, mysterious, ditch,

equipment, drifting, emerge, Greedy, melts, mixture, litter, chase,

harvest, import, include, safe, life, private, rural, salt, cloudy, light, health, come, free, hate

Fill in the gaps with either DO or DOES and write an answer to each question.

1. _____cats play football? No, they don`t
2. _____Pamela Anderson have blonde hair? No,_____
3. _____your girl/boyfriend like swimming? Yes,_____
4. _____David Beckham play football for England? No,_____
5. _____you want to come with me? Yes,_____
6. _____he always do that? No,_____
7. _____they like dogs? Yes,_____
8. _____your father speak German? No,_____
9. _____your wife/husband come from Argentina? Yes,_____
10. _____Chileans like Tango? No,_____
11. _____he sing in the shower? Yes,_____
12. _____your grandmother have a dog? No,,_____
13. _____you want an ice cream? Yes,_____
14. _____your friends like you? No,_____
15. _____you have a lot of money? Yes,_____

.6 Underline the nouns and circle the verbs.

a. The dog chased the cat.

b. My mom cooked dinner.

c. Ali rode his bike to school.

d. Dad mowed the grass on Saturday.

e. My brother swims in the lake.

f. Amna waved goodbye to her sister.

g. My friend Saba loves to eat pizza.

Q.7 Write meanings.

Important, treat, gentle, injured, tness, mammals,

polite, petition, collapse, scampered, mesmerized,

ancient, pleading, gestures, paralyze, anxious, disgust-

ing, exist, core, extinct, evolution, texture, squeeze,
clustered, clumsy, infect, squeeze, mysterious, ditch,
equipment, drifting, emerge, Greedy, melts, mixture, litter, chase,

Q.8 Write down 15 compound words.

Q.9 Comprehension

A Day at the park

I love going to the park with my friends. We always play on the swings when we get there. Also, my friends and I climb on the ropes. we get excited when the ice cream man comes. We have to wait in line to get some. After we nish our ice cream, we usually play tag.

I love to run around and catch my friends. They run very fast! Another game we play is Hide and seek. After I count to ten, I have to nd all of my friends. I look for my friends under the slide and behind the benches. It is easy to nd them all! After the game, our moms tell us it is time to go home. It has been a busy day for all of us!

Put the sentences in order from 1- 6 according to the paragraph!

---------- We play tag.
---------- I look for my friends under the
---------- slide.
---------- My friends and I play on the
---------- swings.
---------- The ice cream man comes.
---------- I climb on the rope.

Q.11 The Past Tense.

All verbs do not add -d or -ed in their past forms.
Some verbs have their own past forms.

go - went
read - read
think - thought
make - made
see - saw
break - broke
sing - sang

Fill in the blanks with the past forms of verbs given in the brackets.

1. She _____ beautiful song (sing)
2. Tom _____ agoal for his team. (score)
3. Mother _____ a cake for us. (bake)
4. He _____ the story many years ago. .....(write)

5. We all _____ at her jokes. (laugh)

6. You _____ the car carefully. (drive)

7. Who _____ the window ? (break)

8. He _____ me for my help. (thank)

9. It _____ to rain heavily last night. (start)

10. I _____ to the temple yesterday. (go)

Q.12 Make sentences of the following:

expensive, feast, mystery, urgently, surprised, harm,

Blame, Violin, squashed, Nasty, Lavished, boasted, fret,

information, Panicked, spitefully disappeared

assistant, citizens, ceremony, argument, host, giant,

disappointed, crowded, joke, enemy, anxious, frequently, argument, visible

Q.13 Write the Comparative, and Superlative.

large, high, deep, small, strange, clear, strong, big, hot, young, black, bright, clean, short, strange, tall, ugly, weak, far, wise, calm, fast, easy, quiet.

Q.14 Some simple questions only a genius can answer.

i. The world largest desert?

ii. Which planet has the feeling that sun rises in the west?

iii. Which scientist got a record of patents for his discoveries?

iv. Where is the longest highway tunnel of the world situated?

v. Which country has the world's one-fourth oil reserve?

vi. Which is the biggest mosque of the world?

vii. Name the dance movement of honey bees to inform others about the presence of food?

Q.15 Contractions.

Write the contraction for each set of words.

1. did not _____

2. could not _____

3. I have _____

5. we have _____

6. he is _____

7. we have _____

8. She will _____

9. I am _____

10. he is _____

Q.16 Read Lesson No.3 " Women as Role Models" and write all the nouns and adjectives mentioned in the lesson.

Q.17 Solve exercises of Lesson No. 3,4,5

SUMMER VACATION TASK

COMPUTER SCIENCE

CLASS: V

Answer the following questions:

Q1. List the characteristics of second-generation computers.

Q2. What are stored programs?

Q.3 Write Two characteristics of computers.

Q.4 Arrange in Ascending order the following units of memory:

TB KB GB MB

Q.5 Which type of memory is known as non-volatile memory?

Q.6 What are input devices? Give two examples

Q.7 What are output devices? Give two examples

Q.8 What is the difference between Primary memory and Secondary memory.

Activities

Q9. Rehman's grandfather told him about the computers that used vacuum tubes and were very large in size.

i. **Which generation of computers is he referring to?**

ii. **Mention the time period of this generation of computers.**

iii. **Mention any three limitations of this g**

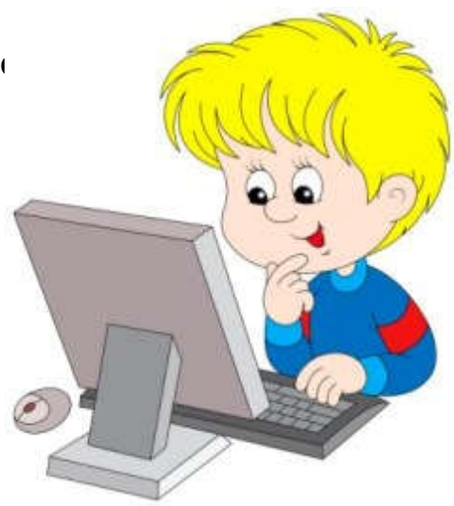

SUMMER VACATION TASK

SCIENCE

CLASS: V

1. Draw and label the diagram of amoeba, paramecium, bacterium cell on half chart paper page # 3

2. Make a flow chart to show classicification of organisms(animal,plants,fungi,algae,monera) on half chart paper page # 3

3.Draw and label the diagram of flower on half chart paper page # 34

4. Draw diagram of water cycle on half chart paper page # 115

5. Define the following terms (Register work)

(i) Collect the 5,5seed of dicot and monocot plants and paste on register page # 6

(ii) Search& write 5 characteristics of birds,reptiles,mammal,amphibians,fishes

Also draw the picture of each.

page # 5

(iii) Define & Make a list of bio degradable and non bio degradable materials 5/5 page # 54

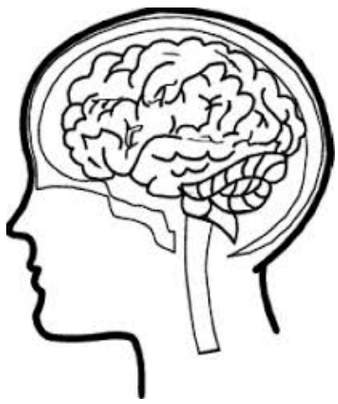

SUMMER VACATION TASK

SOCIAL STUDIES

CLASS: V

1۔ شہریت سے کیا مراد ہے؟

2۔ انسانی حقوق سے کیا مراد ہے؟

3۔ روزمرہ زندگی کے 3 آداب تحریر کریں؟

4۔ ڈیجیٹل شہری سے کیا مراد ہے؟

5۔ آن لائن ہوتے ہوئے اختلاف رائے سے نمٹنے کے 4 اصول تحریر کریں؟

6۔ اقوام متحدہ کے انسانی حقوق کے اعلامیے کے اہم نکات بیان کریں؟

7۔ امن اور ہم آہنگی کے کیا اثرات ہوتے ہیں؟

8۔ امن قائم کرنے کے کون کون سے طریقے ہیں؟

9۔ آزادی اظہار کی کیا اہمیت ہے؟

سبق ثقافت کی پڑھائی کریں اور ان سوالات کے جوابات دیں۔

10۔ ثقافت سے کیا مراد ہے

11۔ گلگت بلتستان اور کشمیر میں بولی جانے والی زبانوں کے نام بتائیں؟

12۔ پاکستان کے قومی دن کون کون سے ہیں؟

13۔ پاکستان کے مشہور صوفیا کے نام لکھیں؟

سرگرمی

14۔ پاکستان کے فنون اور دستکاریاں کوں کون سی ہیں تفصیل لکھیں اور تصویریں چسپاں کریں؟

15۔ پاکستان میں پائے جانے مختلف پاکستانی ثقافتی گروہوں کے نام تصویروں کی مدد سے واضع کریں؟

SUMMER VACATION HOME TASK **CLASS-V**

MATHEMATICS

Q.1: Find the LCM of the following by division method.

i). 15, 25, 40, 80 **ii). 28, 56, 112, 140**

iii). 27, 36, 72, 144

Q.2: Solve the following fractions:

i). $\frac{3}{20}+\frac{4}{30}$ **ii).** $\frac{15}{17}-\frac{25}{34}$

iii). $\frac{3}{7}-\frac{1}{8}$ **iv).** $\frac{9}{10}-\frac{1}{2}-\frac{1}{5}$

v). $\frac{13}{14}-\frac{1}{3}-\frac{1}{5}$

Q.3: Verify the following.

i). $\frac{5}{9}+\frac{3}{9}=\frac{3}{9}+\frac{5}{9}$ **ii).** $\frac{1}{3}+(\frac{2}{3}+\frac{5}{3})=(\frac{1}{3}+\frac{2}{3})+\frac{5}{3}$

iii). $\frac{3}{19}+(\frac{7}{19}+\frac{5}{19})=(\frac{3}{19}+\frac{7}{19})+\frac{5}{19}$

Q.4: Multiply the following by using diagrams. (Ex 3.4 pg# 35)

i). $\frac{3}{4}\times 6$ **ii).** $\frac{1}{3}\times 5$

iii). $\frac{5}{9}\times 8$

Q.5: Verify that:

i). $4\frac{1}{4}\times 1\frac{4}{5}=1\frac{4}{5}\times 4\frac{1}{4}$ **ii).** $3\frac{2}{3}\times\frac{1}{9}=\frac{1}{9}\times 3\frac{2}{3}$

iii). $(1\frac{2}{3}\times 2\frac{3}{4})\times 3\frac{1}{5}=1\frac{2}{3}(2\frac{3}{4}\times 3\frac{1}{5})$

Q.6: Solve the following.

i). $2\frac{1}{3}\times(\frac{2}{3}+\frac{3}{5})\div\frac{2}{5}$ **ii).** $\left[2\frac{4}{9}-\{\frac{4}{9}-(\frac{5}{9}-\frac{1}{3})\times 9\right]$

iii). $\left[\{(\frac{9}{10}\div 3)+\frac{7}{10}\}-\frac{1}{5}\right]$

Q.7: Find LCM by prime factorization:

i). 25, 40 , 75, 100

ii). 28, 56, 140, 420

iii). 30, 45, 80, 125

Q.8: Solve the following questions.

i). Find the smallest number which is exactly divisible by 45, 135 and 225.

ii). Find the greatest number which exactly divides 45, 135 and 180.

Q.9: Draw geometrical shapes on chart.

Q.10: Write tables: 2-19

SUMMER TASK **DRAWING**

CLASS: V

Q 1: Draw a birthday cake along with balloons. Colour it and do it on white hard chart .

Q 2: Draw a scene of sunset . Do it with poster colour on white hard chart .

Activity No 1

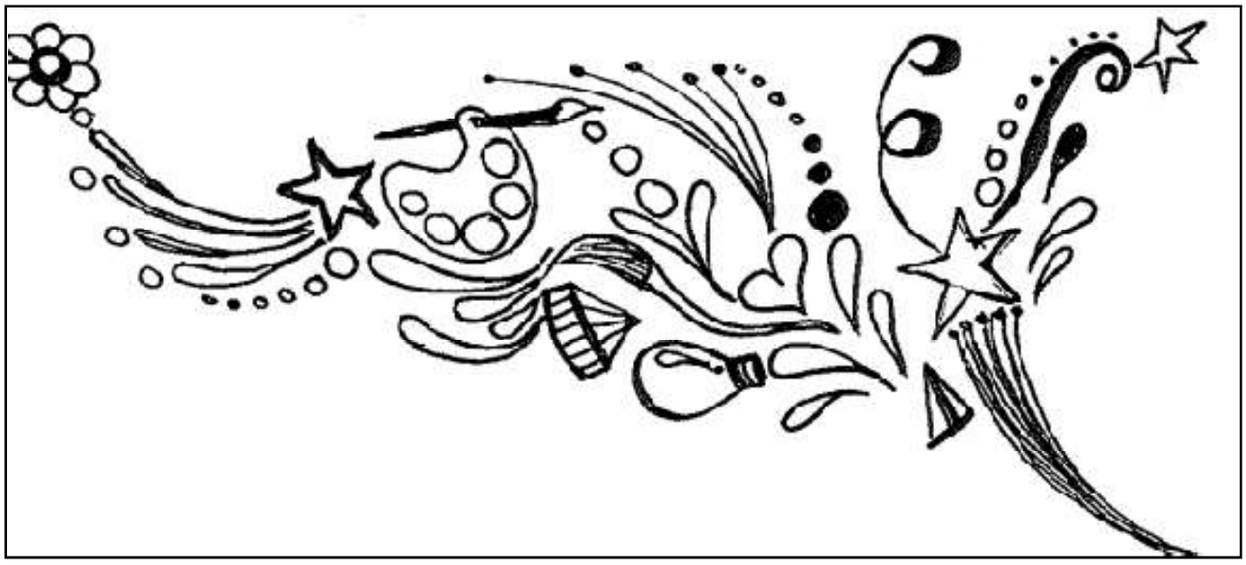

Activity Name :Doodling design

Material : colorful pointers , white chart (1)

Method

1: Draw 5 x5 inch box .

2: Random sketch as shown in Example .

Activity No 2

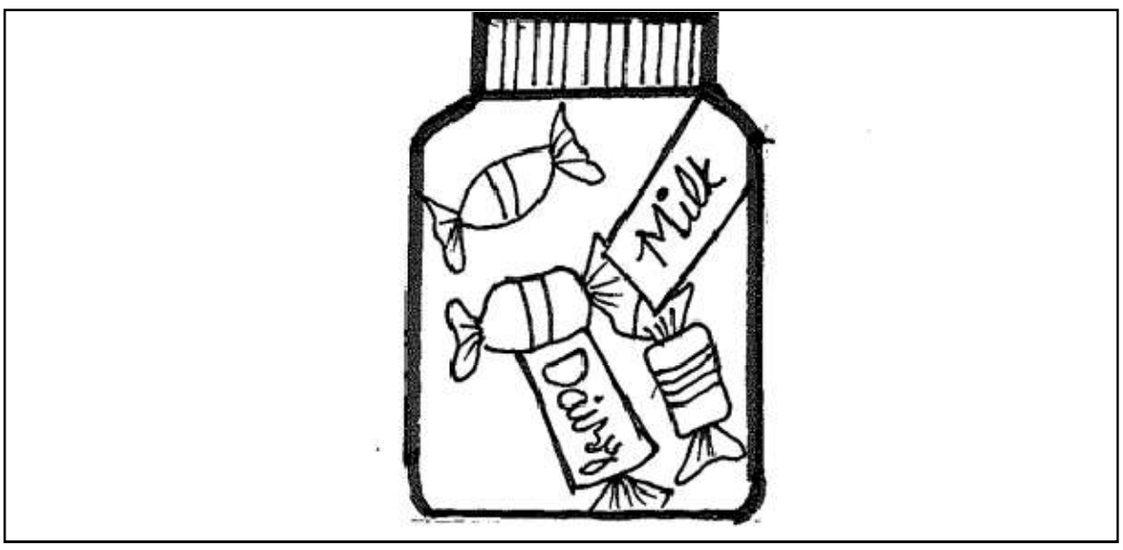

Activity Name :Fill the Jar

Material : Empty wrappers of candies , chocolates , toffees , UHU , Yellow computer sheet (1) , black marker (1)

Method

1 : Draw a Jar by using black marker .

2 : Paste wrappers in it .

Activity No 3

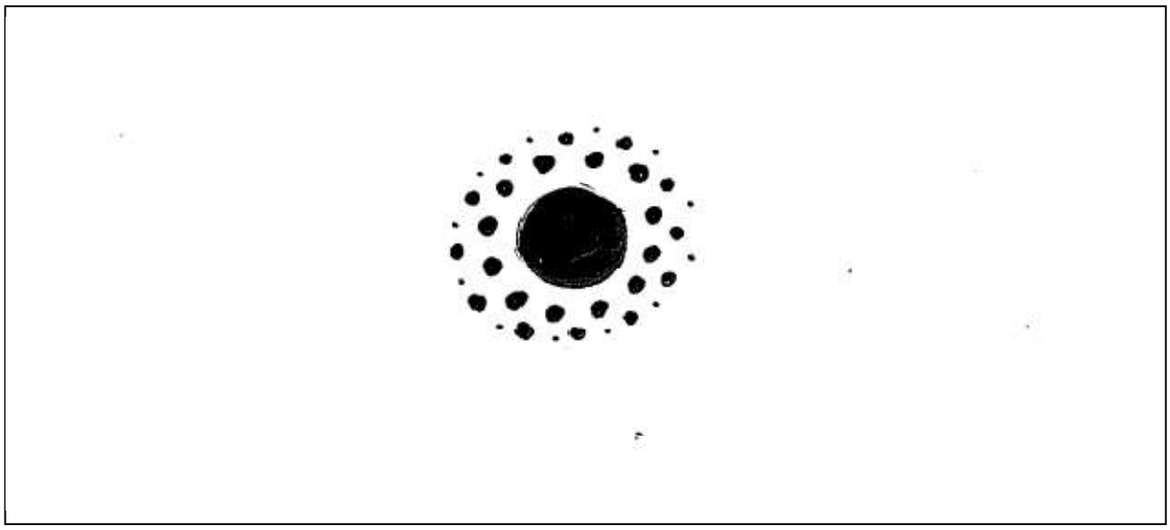

Activity Name :Dotted design

Material :colourful pointers , white computer sheet (1) .

Method

Make 4 different dotted designs

Activity No 4

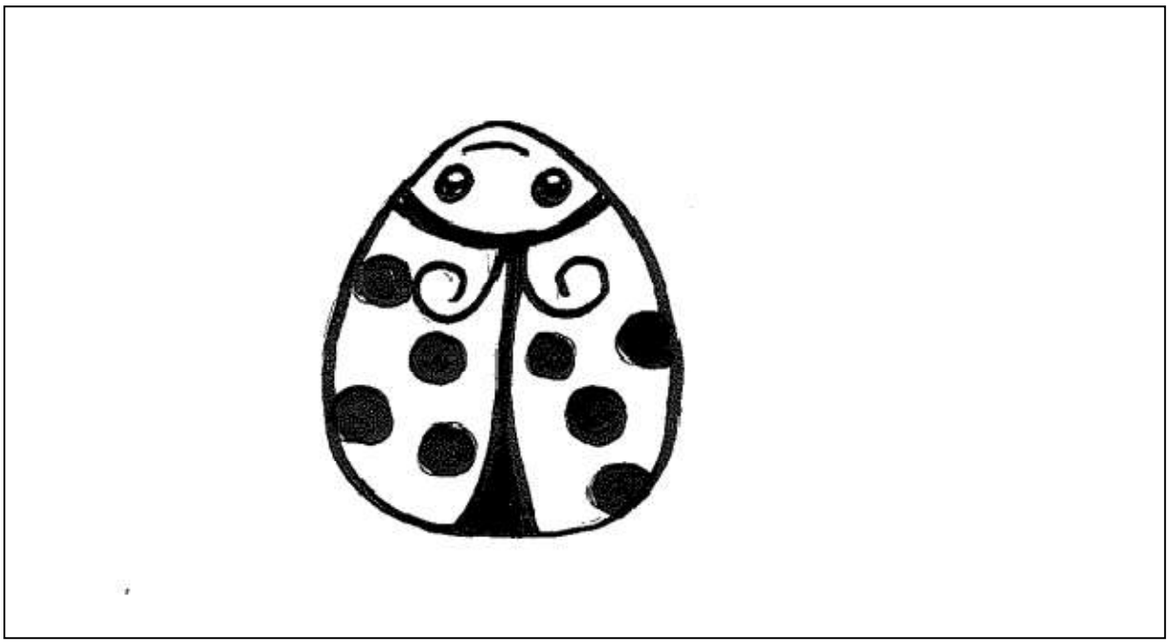

Activity Name :Stone painting

Material : stones of different sizes , poster paints , paint brush

Method

1: Draw cartoon ,insect and flower design on stones

2: Paint them as shown in example .

اسلامیات (جماعت پنجم)

چھٹیوں کا کام

سوال 1: ناظرہ پارہ نمبر 9 تا 12

درست تجوید، لفظوں کی پہچان، رموز و اوقاف کا خیال رکھتے ہوئے روزانہ تلاوت کی مشق کریں۔

سوال 2: حفظ

(الف) چھ کلمے، آیۃ الکرسی، دعائے قنوت، سورۃ الفیل، سورۃ قریش اور چھ احادیث مبارکہ صفحہ نمبر 8،7 زبانی یاد کریں۔

(ب) حفظ و ترجمہ:۔

مکمل نماز درست تلفظ کے ساتھ مع ترجمہ یاد کریں؟

سوال 3: دُعائیں "حفظ"

سفر کی دُعا، گھر میں داخل ہونے کی دُعا، گھر سے نکلنے کی دُعا، سونے کی دُعا، جاگنے کی دُعا، کھانا کھانے کے بعد کی دُعا

سوال 4: (الف): قرآن و حدیث کی روشنی میں آخرت کی اہمیت واضح کریں۔

(ب) آخرت میں کامیابی کا انحصار کس بات پر ہے اور آخرت کے کوئی سے تین نام تحریر کریں۔

سوال 5: عیدین کسے کہتے ہیں نیز مندرجہ ذیل پر نوٹ لکھیں۔

(الف): عید الفطر (ب): عید الاضحیٰ (ج): عیدین کے احکام و آداب

سوال 6: (الف): ہجرت کے معنی اور ہجرت مدینہ کے نتائج تحریر کریں۔

(ب) مواخاتِ مدینہ کی اہمیت اور اثرات تفصیل سے بیان کریں۔

سوال 7: قرآن و سنت کی روشنی میں عفو و درگزر اور رحم دلی کی اہمیت واضح کریں۔

سوال 8: چغل خوری کے معنی و مفہوم اور چغل خوری کے نقصانات بیان کریں۔

سوال 9: حضرت عیسیٰؑ کے حالات زندگی اور معجزات کے بارے میں تفصیل سے لکھیں۔

سوال 10: عیدین کی دس مسنون سُنتیں اور فطرانہ کے بارے میں معلومات اکٹھا کریں اور لکھیں۔

5۔فاعل اور مفعول کو مد نظر رکھتے ہوئے مناسب فعل لکھ کر جملے مکمل کریں۔

i). فاختہ شاخ پر ---------ہے

ii). آج میں سیر کے لیے ----------

iii). ساجد نے خط---------

iv). بچوں نے گیت گایا

6۔خالی جگہ پر مناسب حروف استفہام لکھ کر جملے مکمل کریں۔

i). میرا قلم---------ہے؟

ii). آپ-------چاہتے ہیں؟

iii). یہ دراز-------کھلے گا؟

iv). یہ----------کی چادر ہے؟

7۔دیے ہوئے جملوں کو درست کر کے لکھیں۔

1۔داداجان نے اخبار پڑھی۔

2۔ثنامیری ہم جماعتی ہے۔

3۔آپ کا کیاحال ہے۔

4۔ماہ رمضان کا مہینہ شروع ہونے میں چند دن باقی ہیں۔

8۔نے، اور، کو، کا استعمال کرتے ہوئے جملے مکمل کریں۔

الف)۔سپاہی------چور-----پکڑا۔

ب)۔مالی-----پودوں---------پانی دیا۔

ج)۔اباجان-------بھائی------ڈانٹا۔

د)۔امیّ جان-----سودالادو۔

9۔آپ نے عیدالاضحیٰ کیسے منائی ایک پیراگراف لکھیں۔

10۔والدین اللہ کی بہت بڑی نعمت ہیں پیراگراف لکھیں۔

2

شالامار باغ لاہور کے باغوں میں خاص تاریخی اہمیت کا حامل ہے۔ اسے مغل میں بادشاہ جہاں نے بنوایا تھا۔ اس باغ کی تعمیر 1637ء میں شروع ہوئی تھی اور اسے 1641ء میں مکمل کیا گیا۔ باغ مستطیل شکل میں ہے۔ اس باغ کے تین حصے ہیں "فرح بخش" یعنی خوشی پہنچانے والا۔ یہ سب سے اوپر والا حصہ ہے۔ درمیانے حصے کو" فیض بخش کہتے ہیں۔ یعنی فائدہ پہنچانے والا۔ سب سے نیچے والے حصے کو" حیات بخش" کہتے ہیں۔ یعنی زندگی بخشنے والا۔ پورے باغ میں 410 فوارے ہیں ان فواروں کا پانی سنگ مرمر سے بنے ہوئے حوضوں میں گرتا ہے۔ یہ فوارے گرمیوں کے موسم میں باغ کو ٹھنڈا رکھنے کے لیے لگائے گئے تھے۔ اس باغ میں سنگ مرمر سے بنی ہوئی پانچ خوبصورت بارہ دریاں ہیں۔ برسات کے موسم میں بادشاہ یہاں بیٹھ بارش کا نظارہ کرتا تھا۔

سوالات:

الف: شالامار باغ کہاں واقع ہے؟

ب: شالامار باغ کس بادشاہ نے بنوایا تھا؟

ج: شالامار باغ کے کتنے حصے ہیں اور انکے نام کیا ہیں؟

د: شالامار باغ میں موجود فواروں کی تعداد کتنی ہے اور وہ کس مقصد کے لیے لگائے تھے؟

2۔ دیے ہوئے جملوں میں مناسب جگہ پر ختمہ اور سکتہ کا استعمال کریں۔

1۔ باجی نے ہمیں اچھی اور دل چسپ کہانیاں سنائیں۔

2۔ توحید نماز روزہ زکواۃ اور حج دین اسلام کے ارکان ہیں۔

3۔ میرے پاس کتاب کاپی قلم اور پنسل تراش ہے۔

4۔ چڑیا گھر میں ہرن ہاتھی زرافہ اور اونٹ بھی تھا۔

3۔ دیے ہوئے الفاظ کے واحد کے جمع اور جمع کے واحد لکھیں

اختیارات۔ حیوانات۔ تجربات۔ رسی۔ لکڑی۔ صفحہ

4۔ دیے ہوئے الفاظ کے متضاد لکھیں۔

بنجر۔ دیہاتی۔ خوبصورتی۔ تازہ۔ نصرت۔ جہنم۔ نقصان۔

اُردُو۔ جماعت پنجم

تفہیم عبارت

مقاصد:

طلبا میں تخلیقی صلاحیتوں کو ابھارنا۔

طلبا کو نصابی متن کے قواعد حل کرنے کے قابل بنانا۔

طلبا کی تفہیمی صلاحیت کا جائزہ لینا۔

نوٹ: تمام سوالات رجسٹر پر خوش خط حل کریں۔

سرگرمی نمبر 1۔ دی گئی عبارت کو غور سے پڑھیں اور سوالات کے جواب کاپی پر لکھیں۔ نیز خط کشیدہ الفاظ کے جملے بنائیں۔

1

ہرمزان نے مسلمانوں کو جزیہ دینے کا وعدہ تو کر لیا مگر اسنے وعدہ پورا نہ کیا۔ اسنے دو مرتبہ ایسا کیا تیسری بار وہ ایران کے ایک شہر کے قلعہ میں جا کر قلعہ بند ہو گیا۔ اسلامی فوج کے کمانڈر اور حضرت محمد ﷺ کے پیارے صحابی حضرت ابو موسی اشعری نے شہر پر حملہ کیا اور شہر فتح کر کے اس پر قبضہ کر لیا۔ ہرمزان نے ایک بار پھر ہتھیار ڈال دیے مگر اس بار ہتھیار ڈالنے سے پہلے اس نے ایک شرط منوائی کہ ہتھیار ڈالنے کے بعد اسے حضرت عمر فاروق رضی اللہ عنہ کے پاس بھیج دیا جائے۔

سوالات:

الف: ہرمزان نے اپنا کونسا وعدہ پورا نہ کیا؟

ب: اس پیراگراف میں کس ملک کا ذکر کیا گیا ہے؟

ج: اسلامی فوج کے کمانڈر کون تھے؟

د: ہرمزان نے اپنی کونسی شرط منوائی؟

اچھی عادات اور اخلاق اپنائیں

1- صبح جلدی اٹھیں اور رات کو جلدی سوئیں۔

2- قرآن پاک پڑھنا سیکھیں اور ہر روز تلاوت کی عادت اختیار کریں۔

3- نماز سیکھیں اور ادائیگی کی باقاعدہ کوشش کریں۔

4- بڑوں کی عزت کریں اور ان کا کہنا مانیں۔

5- کتابیں پڑھنے (مطالعہ) کی عادت اپنائیں۔ اور ہر روز ایک کہانی یا سبق پڑھیں۔

6- اپنے نصاب میں شامل تمام اسباق پڑھیں۔

7- ہر کام کے لیے وقت مقرر کریں۔

8- پڑھائی کے وقت پڑھیں اور کھیل کے وقت جی بھر کر کھیلیں۔

9- تمام کام خوشخط انداز میں ضبط تحریر لائیں۔

موسم گرما کی چھٹیوں کا کام

ڈویژنل پبلک سکول و انٹر کالج چیچہ وطنی

DIVISIONAL PUBLIC SCHOOL & COLLEGE
Faith Unity Discipline
ایمان اتحاد تنظیم
CHICHAWATNI

CHICHAWATNI CAMPUS

جماعت: پنجم

نام طالب علم: _____ آئی۔ڈی نمبر: _____

ولدیت: _____ سیکشن: _____

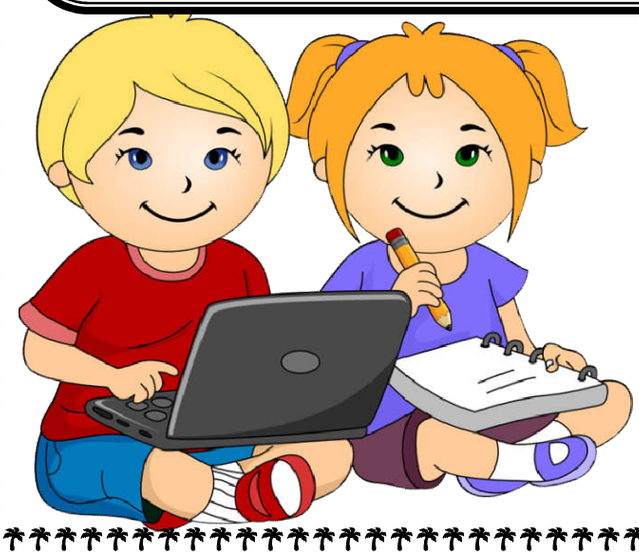